배움 10. 레켄렉으로 나타낸 수 파악하기 레벨2

월 일

1. 도전 30초! – ( )안에 알맞은 수를 최대한 빨리 써보세요.

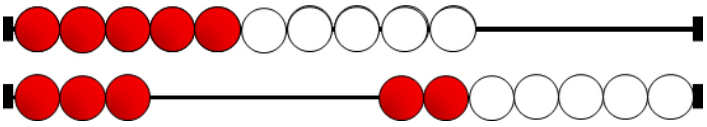

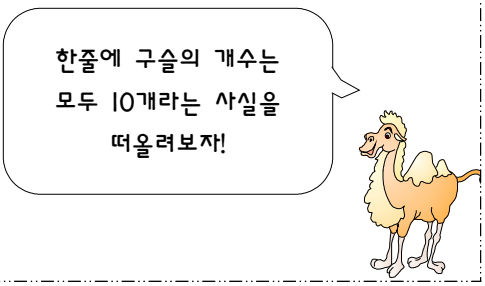

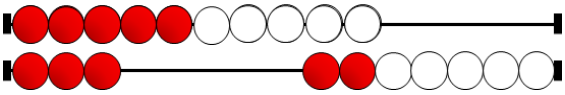

( )

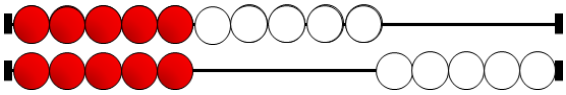

( )

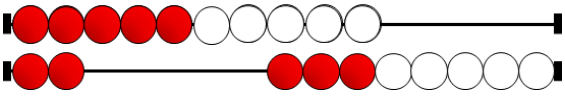

( )

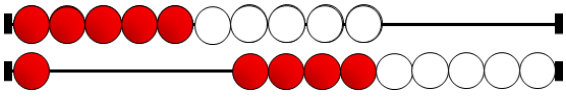

( )

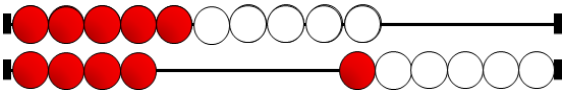

( )

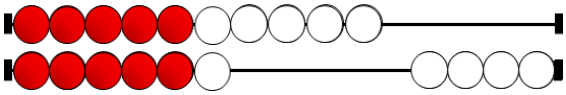

( )

2 도전 30초! – (　　)안에 알맞은 수를 최대한 빨리 써보세요.

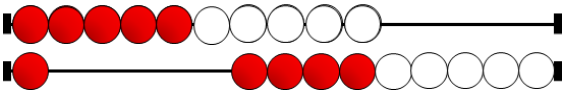

(　　)

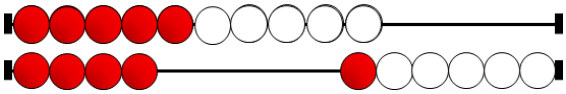

(　　)

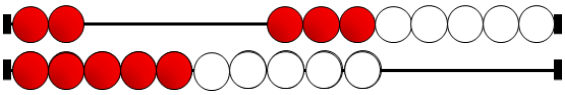

(　　)

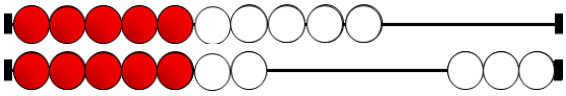

(　　)

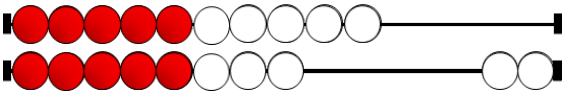

(　　)

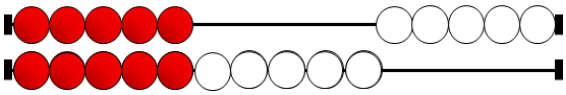

(　　)

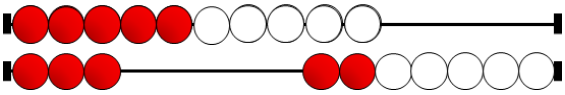

(　　)

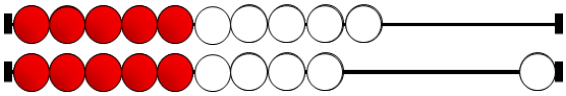

(　　)

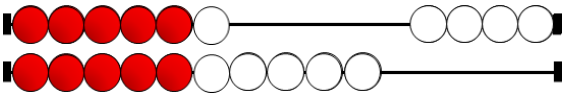

(　　)

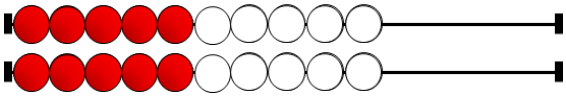

(　　)